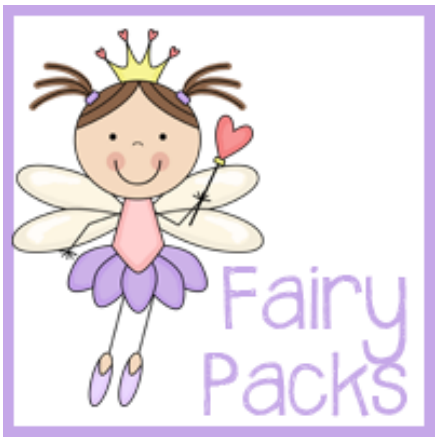

Fairy
K-2nd Pack

Thanks for downloading the Fairy K-2nd Pack!
Be sure to check back for more Unit Studies!

Please note the terms of use:
These printables are provided free of charge and are for personal use only.

You may:
Print as many copies as you'd like
Use them in a group or classroom setting
Share the link to my blog to other people who are interested in the pack
Post online about the pack giving proper credit back to RoyalBaloo.com

Clip purchased from
Scrappin Doodles

You may not:
Sell or distribute this file
Host this file on your own website
Upload this file to a shared website (i.e. 4shared.com)
Claim these files or sell them as your own
Link directly to the pdf file online
Print and sell them to others|

I reserve the right to change these terms of use at any time.

Thanks Erin @Royal Baloo

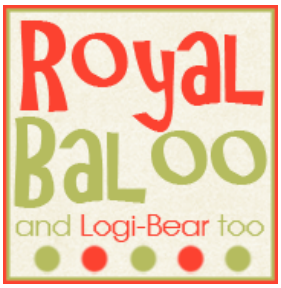

©RoyalBaloo.com

Table of Contents

Froggy Number Bonds.....3
Fairy ABC Order.....4
Color the Nouns.....5
Spin the Time.....6
Fairy Word Search.....7
Word Scrambles.....8
Roll and Color.....9
1-1 Addition Puzzle.....10
11-20 Addition Puzzle.....11
Skip Count by 10s Puzzle.....12
Spin Addition.....13
Spin Subtraction.....14
Fairy Addition.....15
Fairy Subtraction.....16
Fairy Coin Matching.....17
Odd/Even Sorting.....18
Roll and Graph.....19-21
Beginning Sounds.....22
Writing.....23
Measuring.....24

©RoyalBaloo.com

Froggy Number Bonds

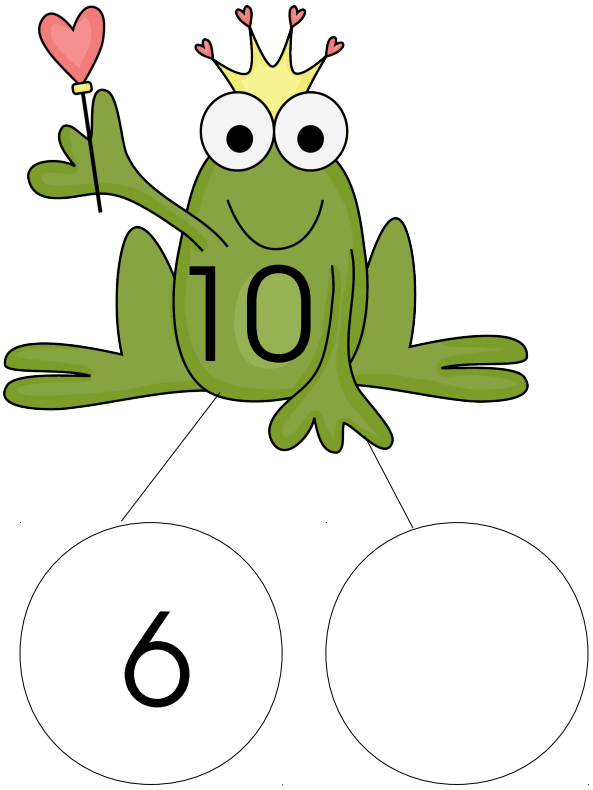

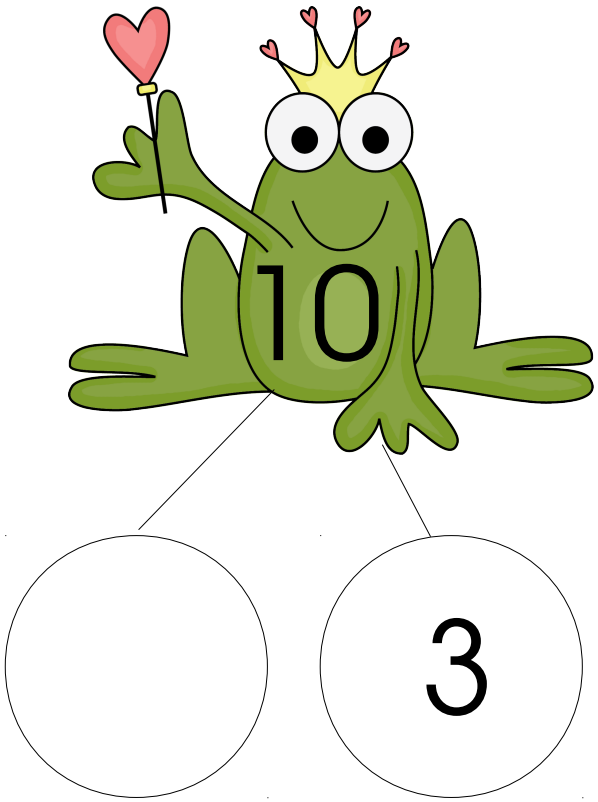

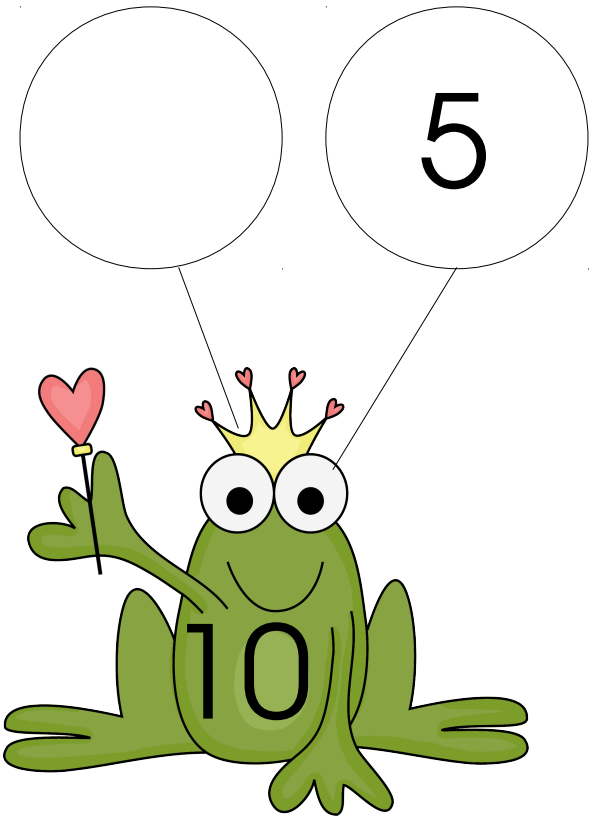

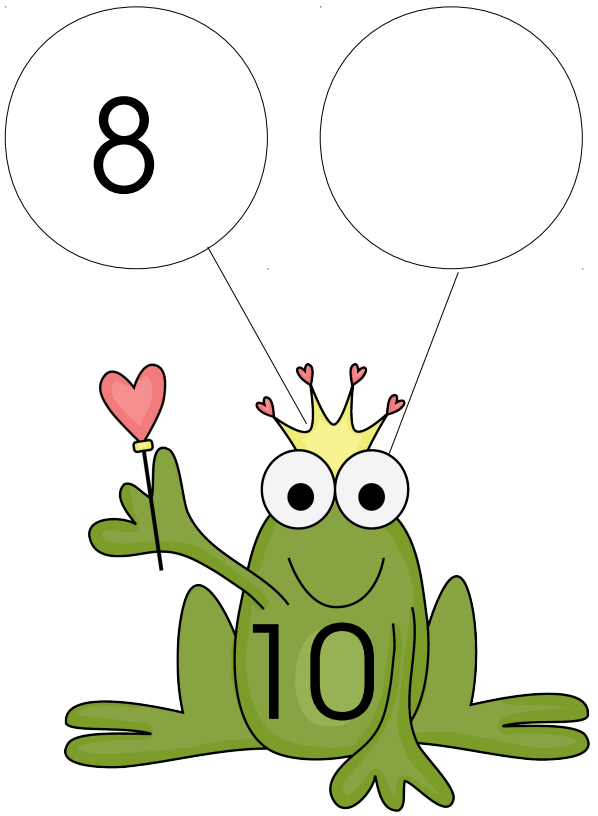

©RoyalBaloo.com

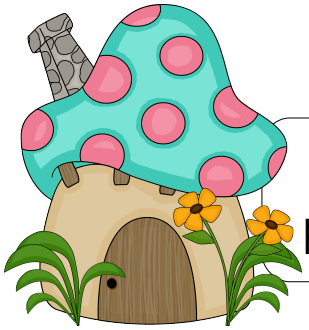

Fairy ABC Order

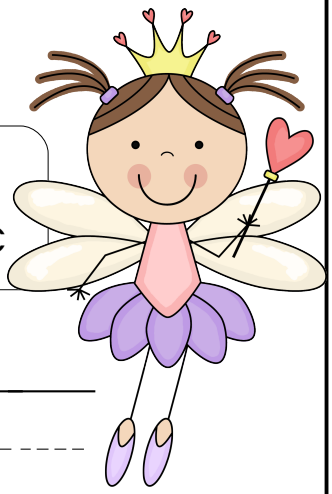

Put the Fairy Words in ABC Order.

fairy hut frog princess
prince flower mushroom magic

1

2

3

4

5

6

7

8

©RoyalBaloo.com

Color the Nouns

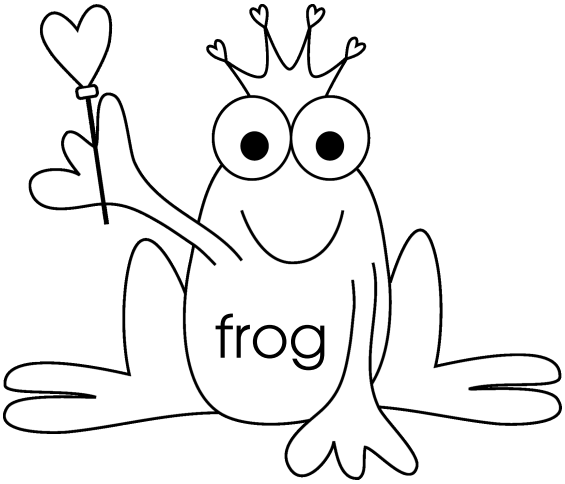

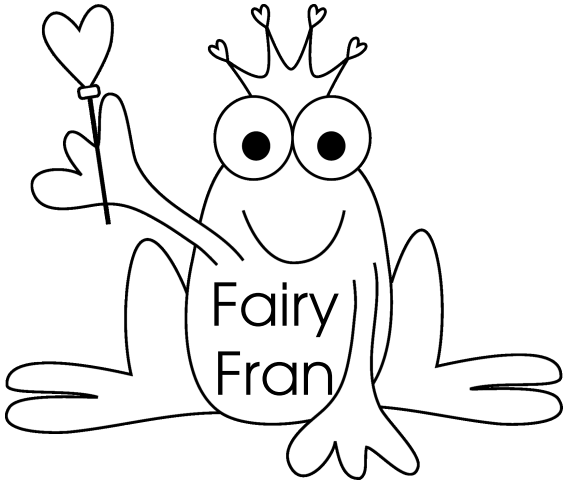

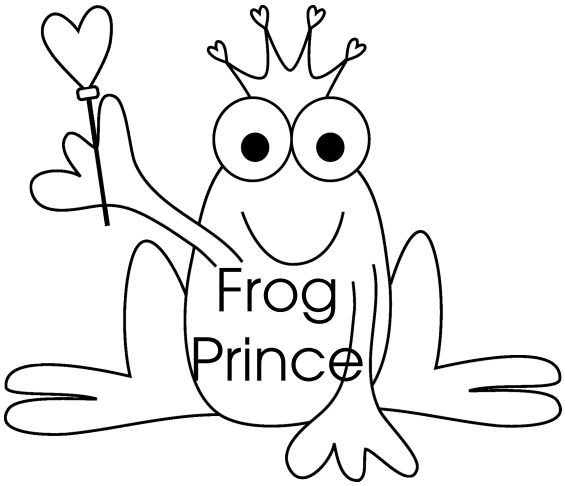

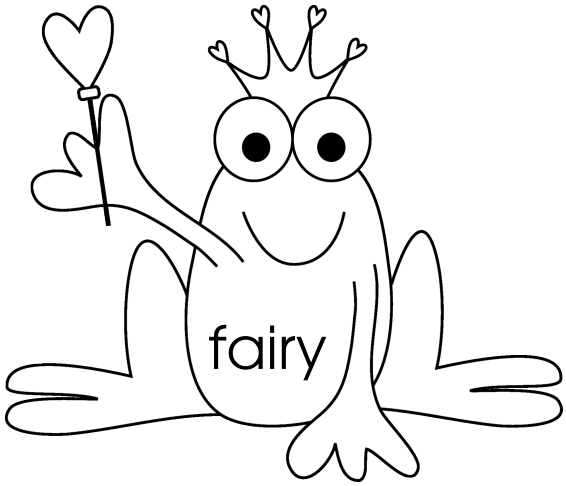

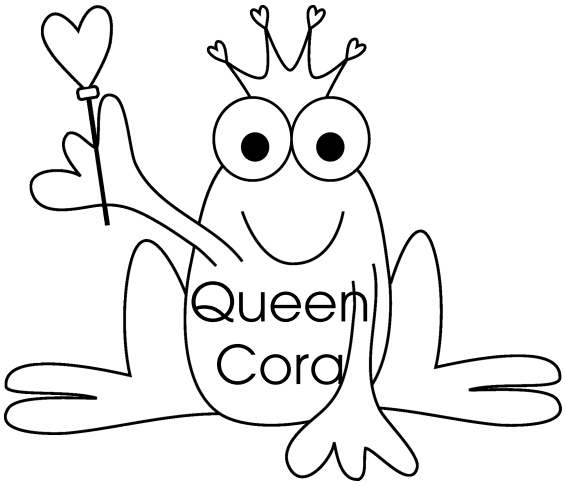

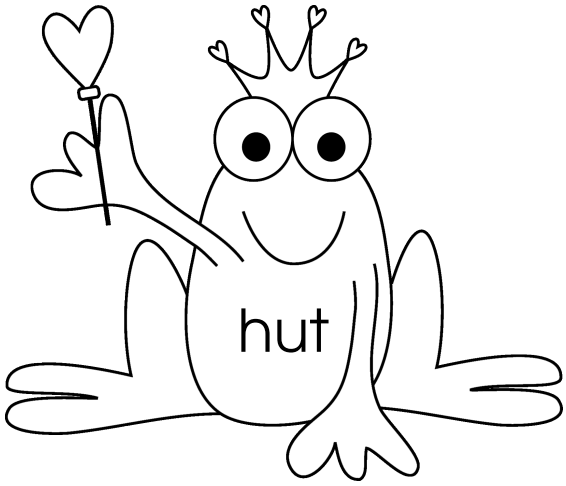

Read the nouns and then color.

common nouns – pink proper nouns - purple

©RoyalBaloo.com

Spin the Time

Then write it on a clock

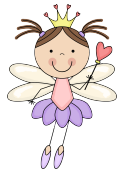

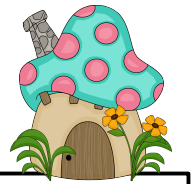

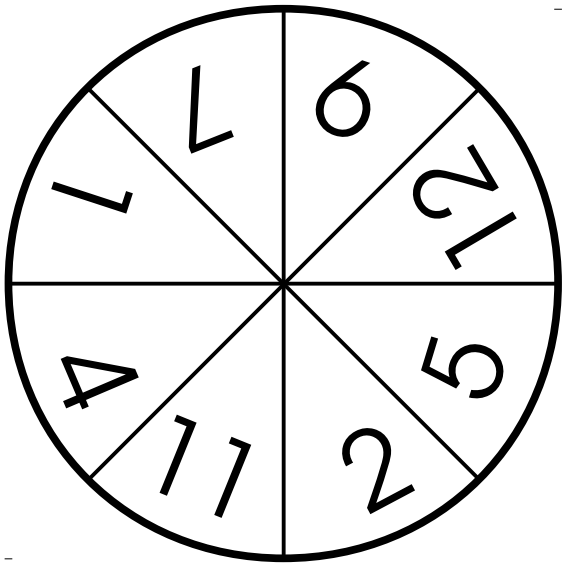

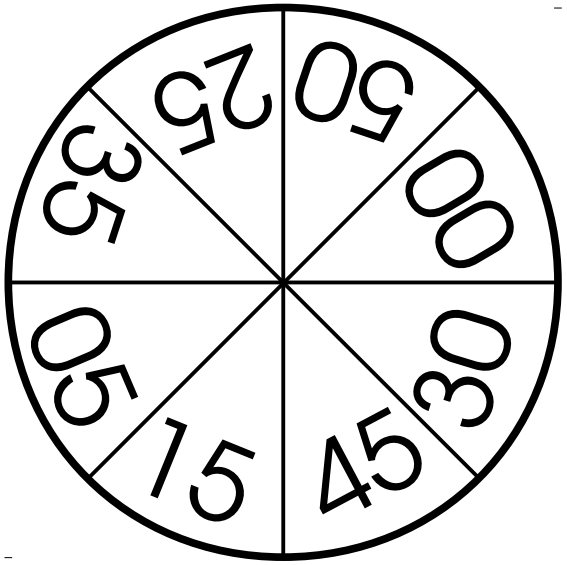

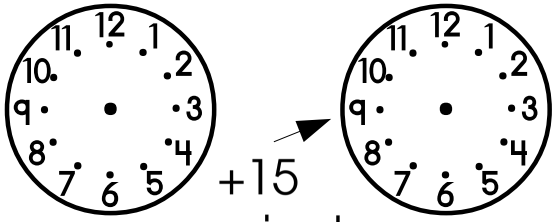

+15 minutes

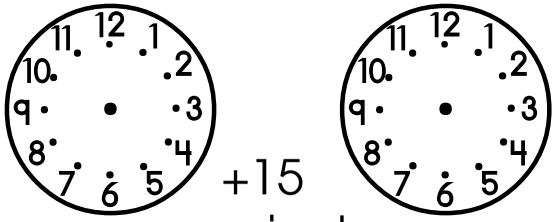

+15 minutes

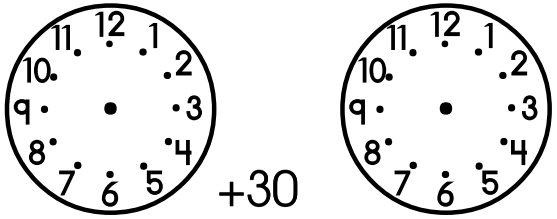

+30 minutes

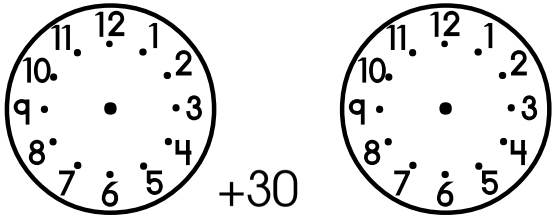

+30 minutes

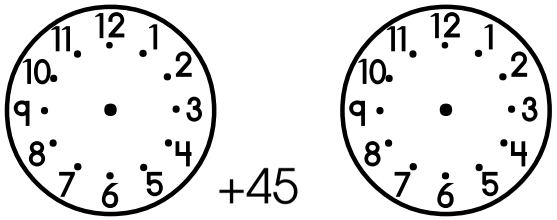

+45 minutes

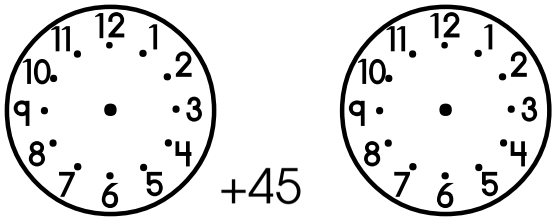

+45 minutes

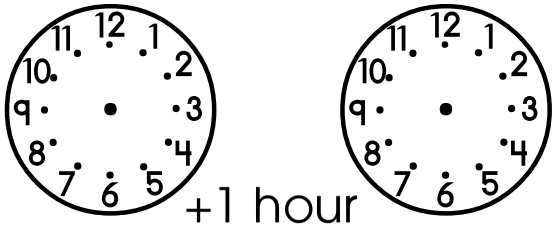

+1 hour

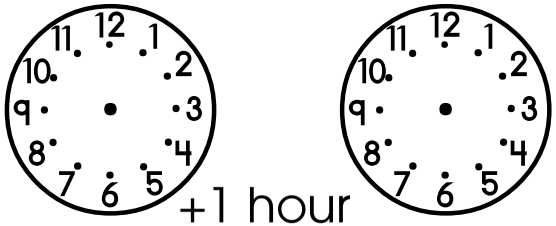

+1 hour

©RoyalBaloo.com

Fairy Word Search

fairy hut frog princess
prince flower mushroom magic

L	M	A	F	A	I	R	Y	S	T	Y	P
R	C	M	V	B	T	Z	H	U	T	L	P
J	K	U	F	M	A	G	I	C	C	T	R
Q	P	S	M	F	D	Q	S	R	P	P	L
B	C	H	D	T	F	Y	N	V	R	M	P
R	S	R	V	C	X	Z	T	Y	I	H	P
F	L	O	W	E	R	L	T	Y	N	B	R
V	R	O	S	D	T	N	H	M	C	Q	I
W	R	M	T	P	C	V	M	T	E	N	N
			H	J	K	T	Y	H	S	Z	C
			P	F	R	O	G	Y	S	M	E

©RoyalBaloo.com

Unscramble the Words

Unscramble the words and then match the word the the correct picture

ohmrsoum

_____

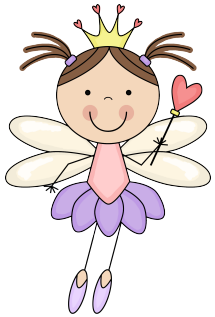

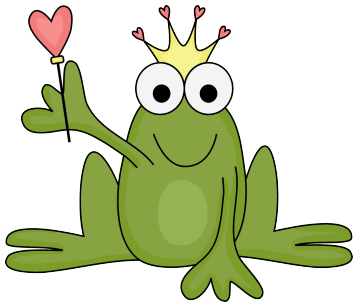

uth

_____

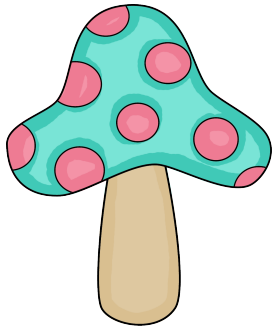

wsfeolr

_____

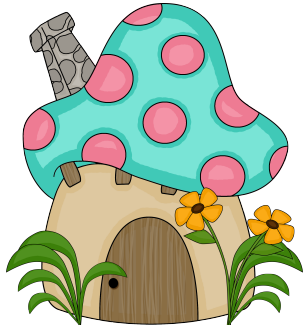

arfyi

_____

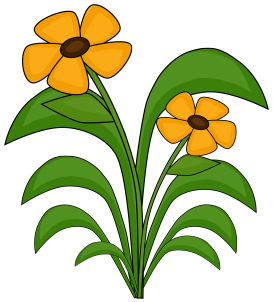

yarfi

_____

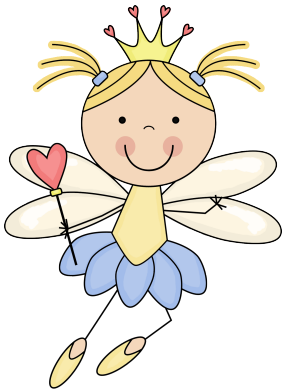

grfo

_____

©RoyalBaloo.com

Roll and Color

Use two dice

5 10 3 3 12 7 9 6 9 4 2 8 5 7 11 10 6 8

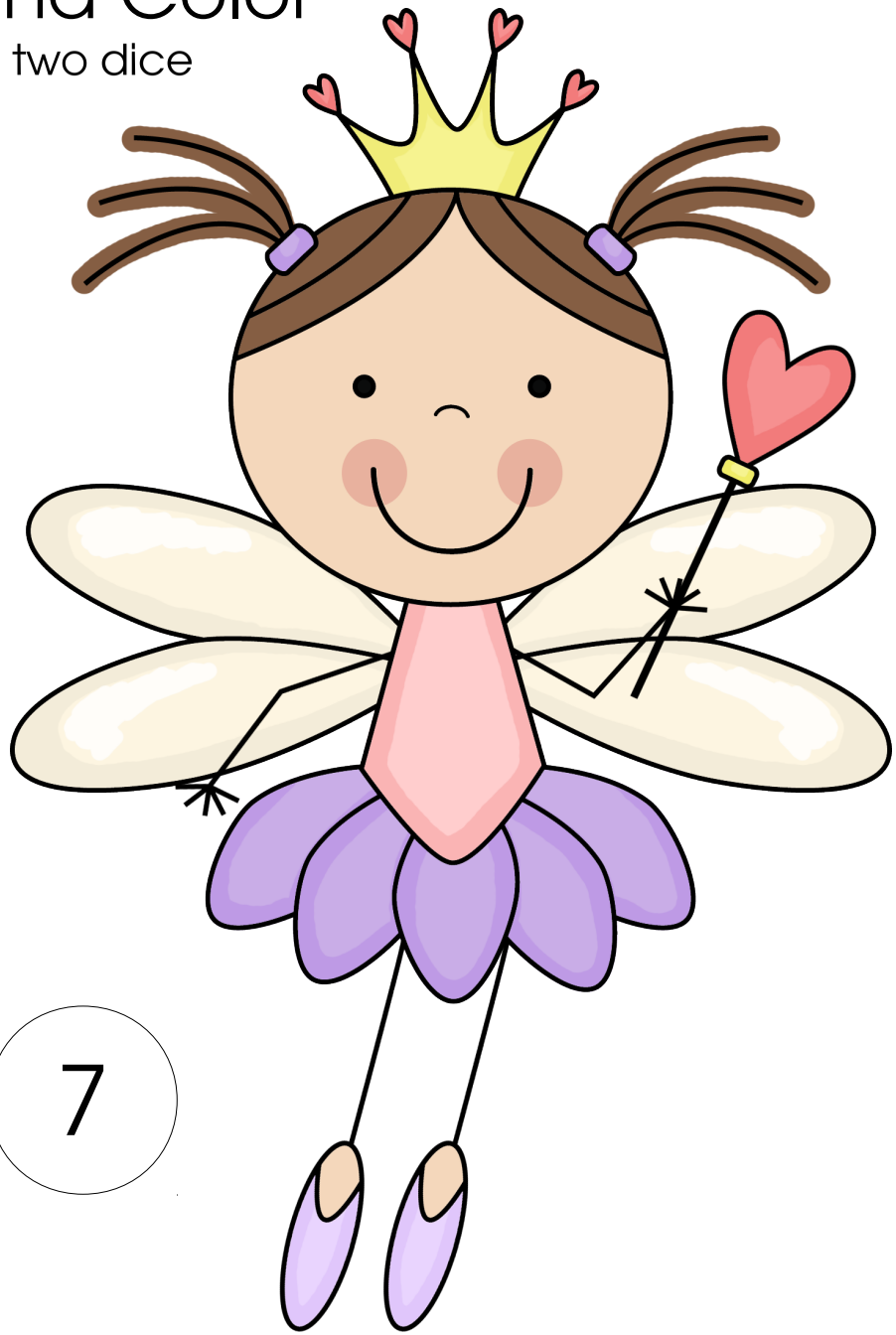

©RoyalBaloo.com

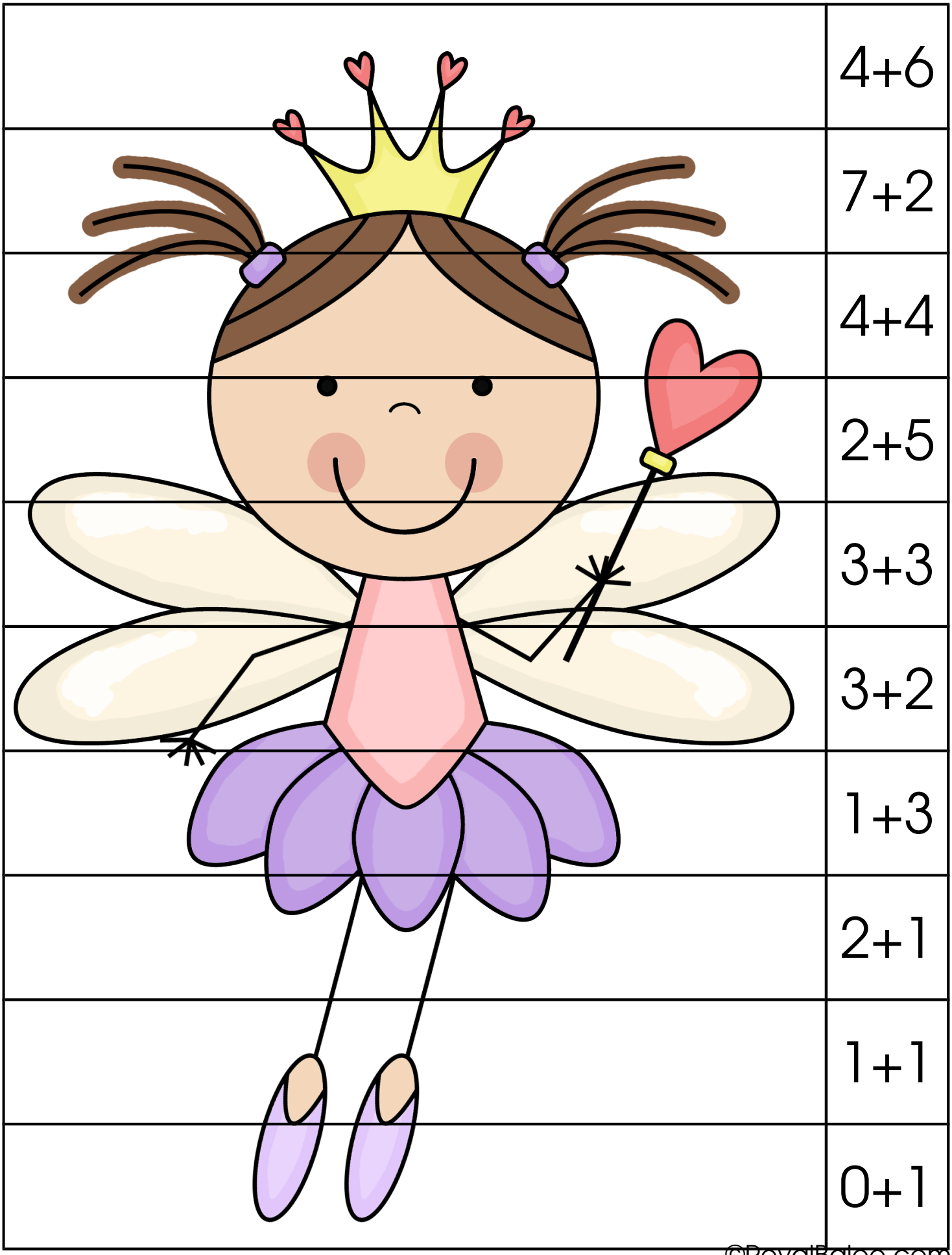

©RoyalBaloo.com

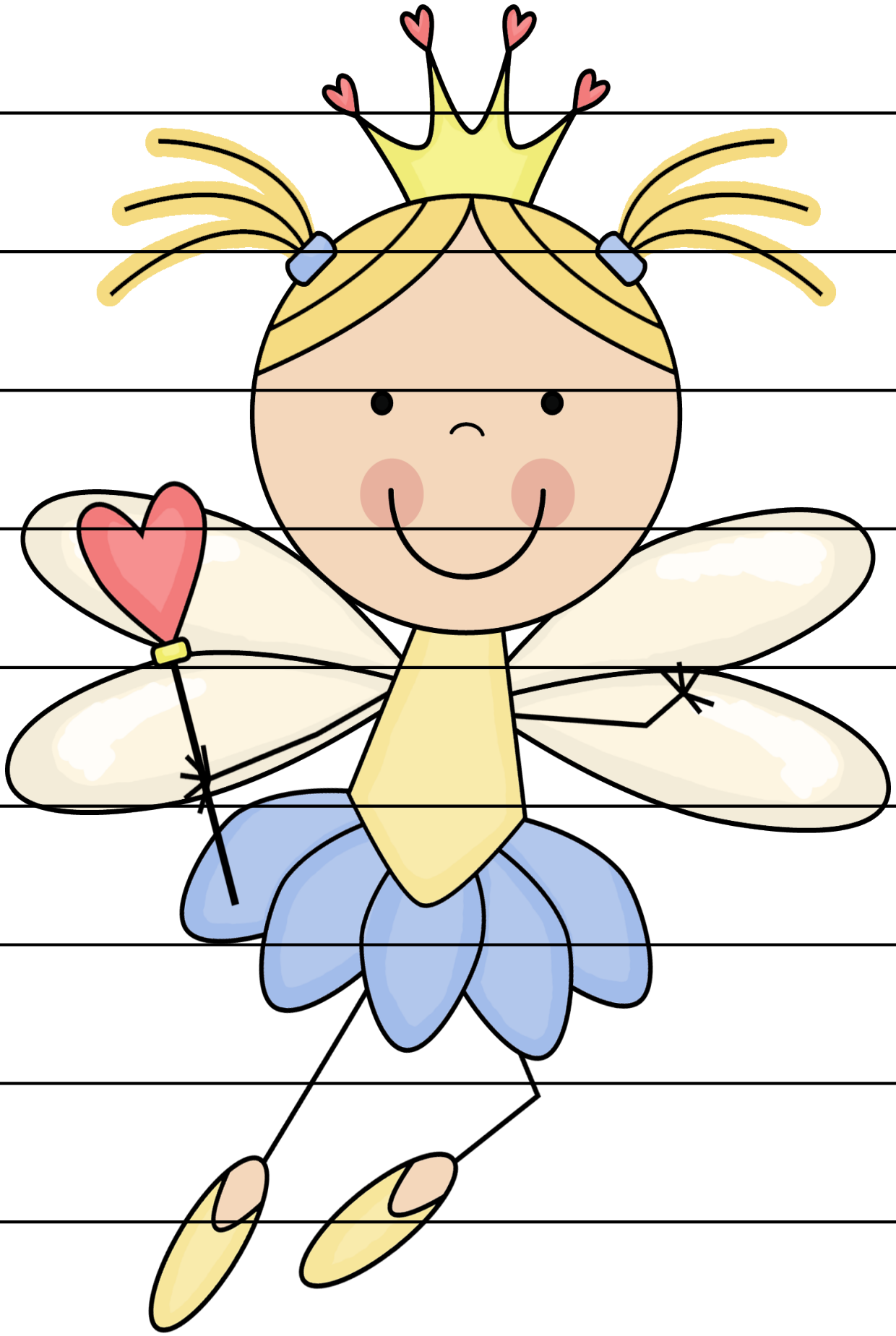

12+8
10+9
9+9
9+8
5+11
7+8
5+9
8+5
6+6
9+2

©RoyalBaloo.com

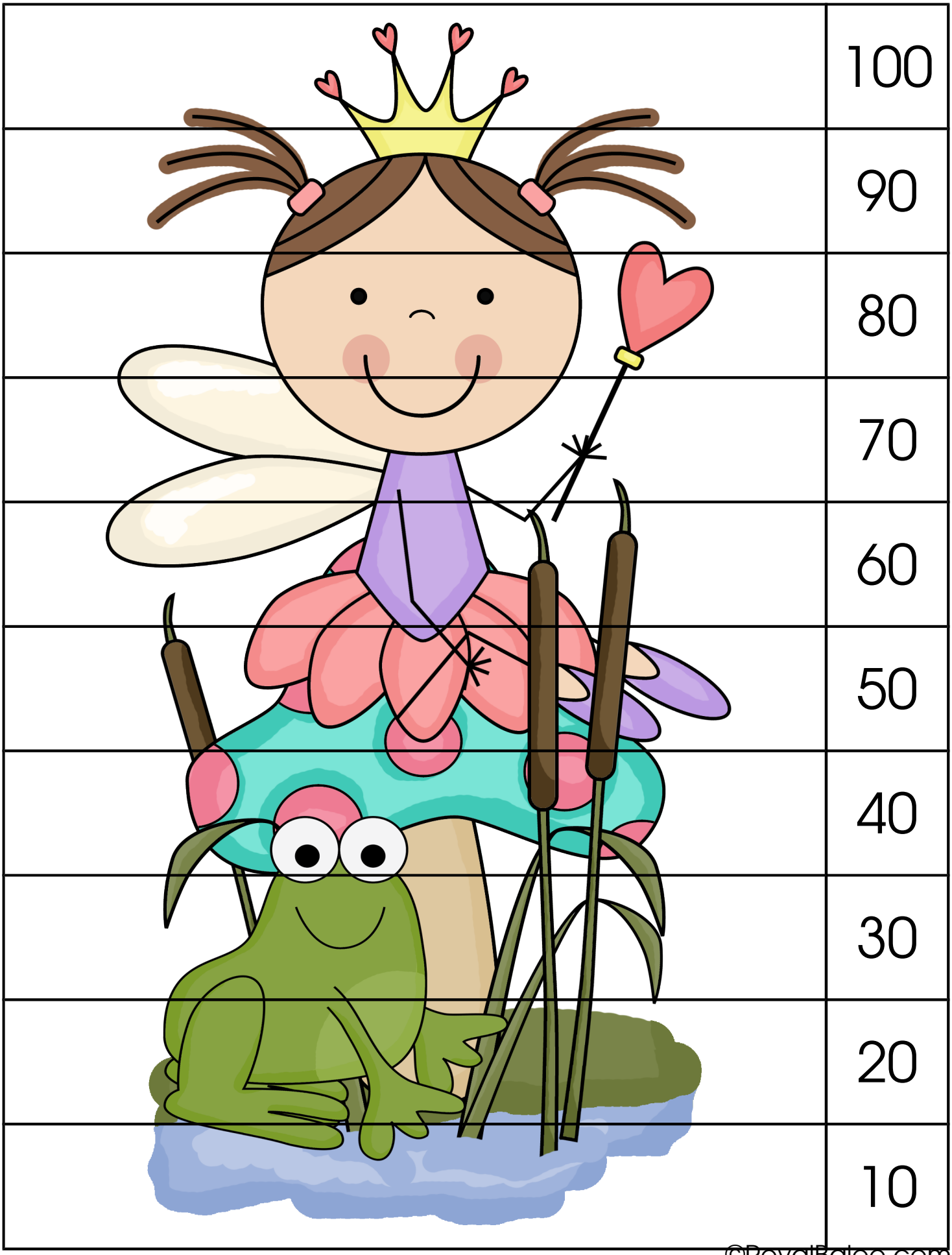

©RoyalBaloo.com

Addition

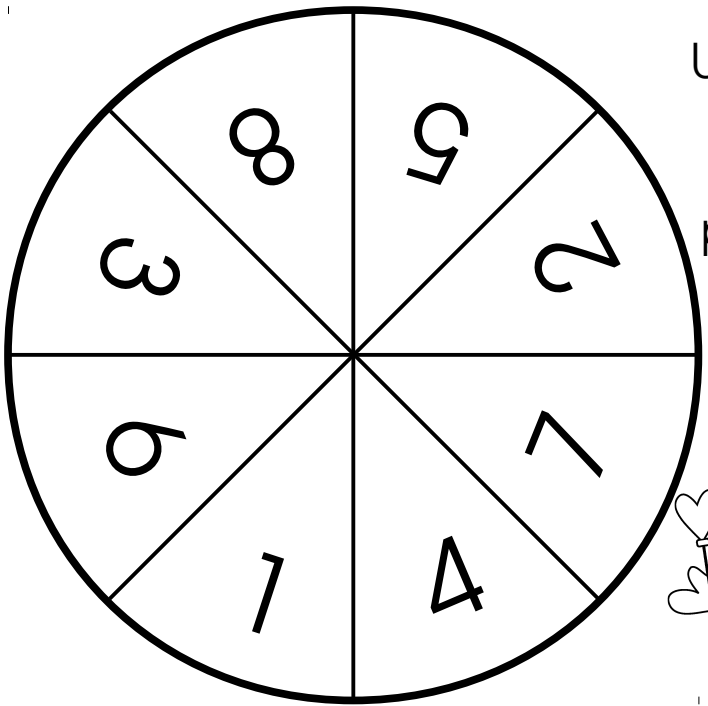

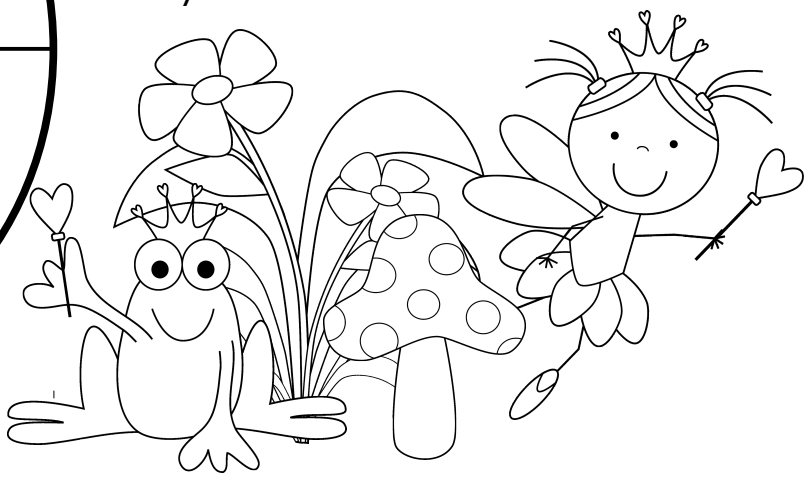

Use a pencil and paper clip for the spinner. Spin to find the number to add for each problem. Color the item when you find the answer.

3 fairies flew to a flower and ____ more fairies flew after them. How many fairies flew to the flower?

3 + _____ = _____

There were 7 frogs in the pond and ____ frogs out of the pond. How many frogs were there?

7 + _____ = _____

The fairies picked 4 mushrooms and left ____ mushrooms on the ground. How many mushrooms were there??

4 + _____ = _____

There were 13 flowers growing in the ground and ____ more in a vase. How many flowers were there?

13 + _____ = _____

©RoyalBaloo.com

Subtraction

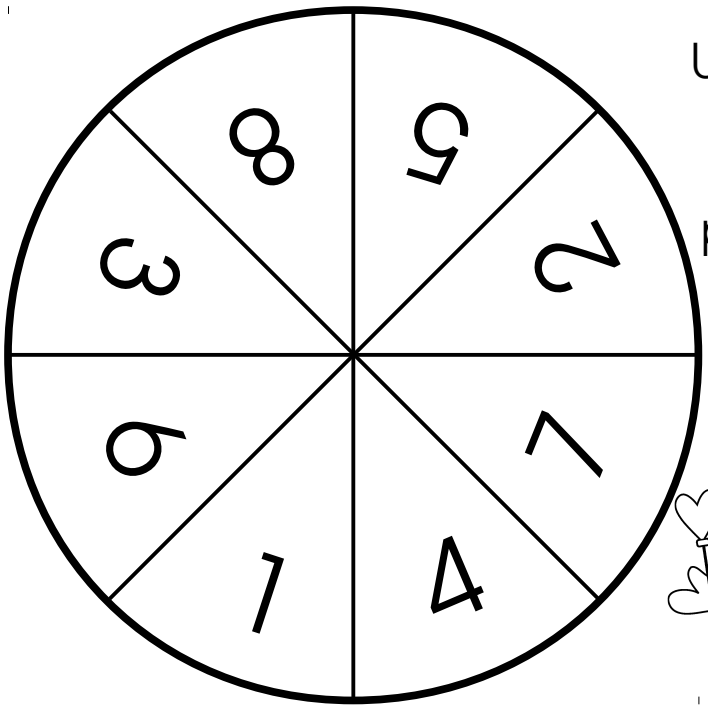

Use a pencil and paper clip for the spinner. Spin to find the number to subtract for each problem. Color the item when you find the answer.

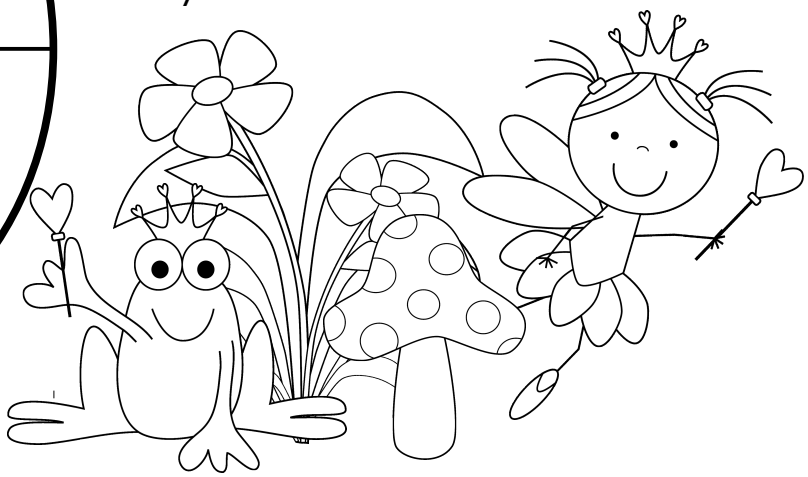

There were 11 frogs on a log. ____ jumped into the pond.

How many were left on the log??

11 - _____ = _____

There were 17 mushrooms growing. The fairies stepped on ____ of them. How many are left?

17 - _____ = _____

There were 14 fairies wearing pink and ____ wearing purple.

How many more were wearing pink?

14 - _____ = _____

We had 12 flowers in the garden. We picked ____ of them.

How many flowers are left?

12 - _____ = _____

©RoyalBaloo.com

Fairy Addition

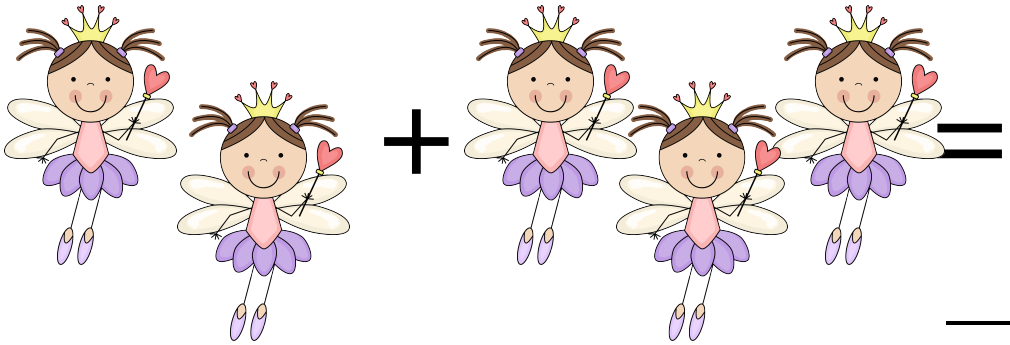

____ + ____ = ____

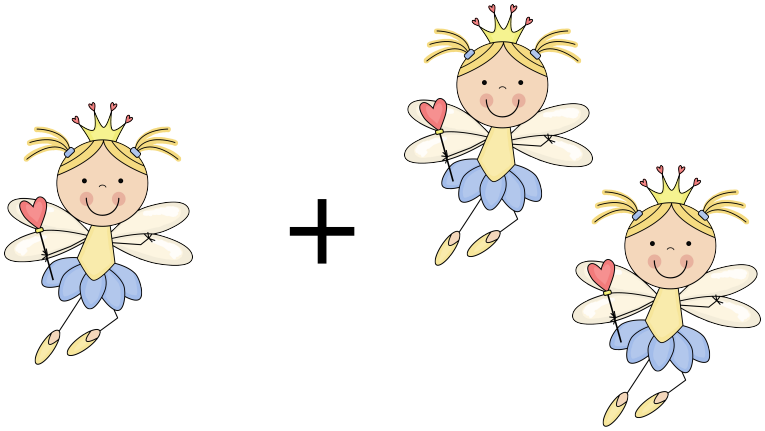

____ + ____ = ____

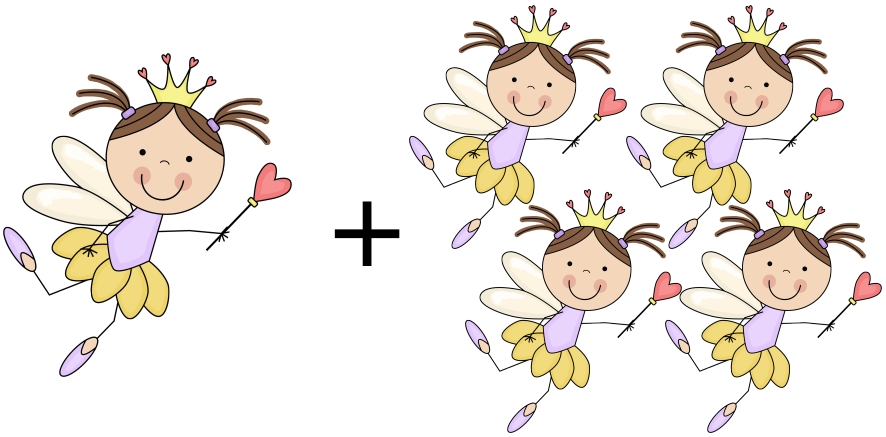

____ + ____ = ____

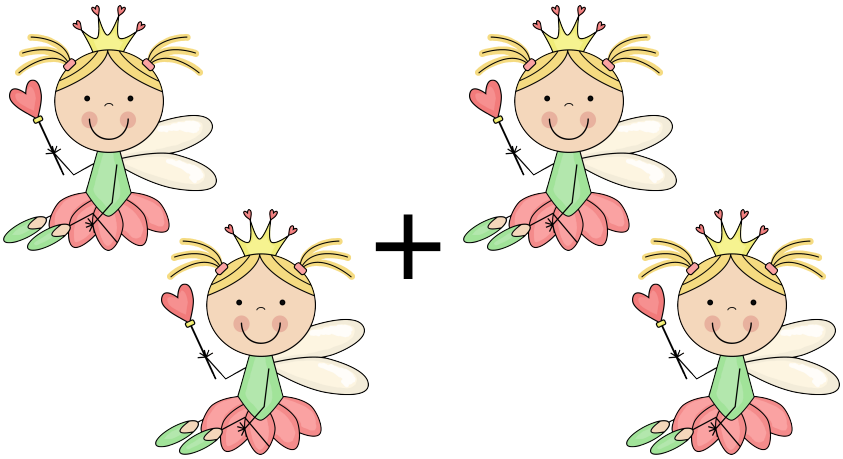

____ + ____ = ____

©RoyalBaloo.com

Fairy Subtraction

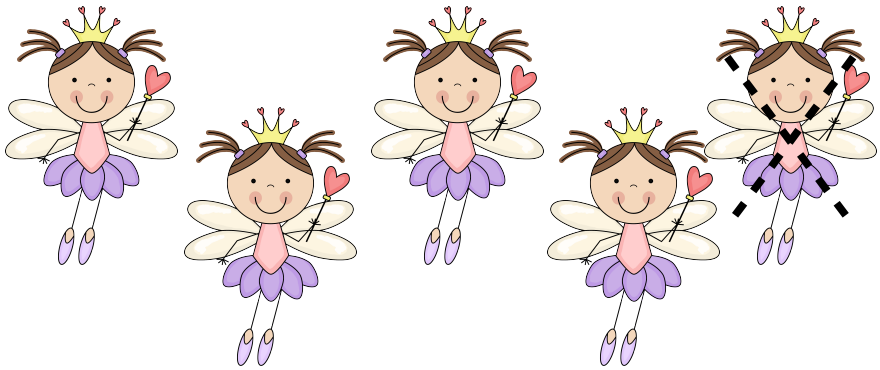

= ☐

____ - ____ = ____

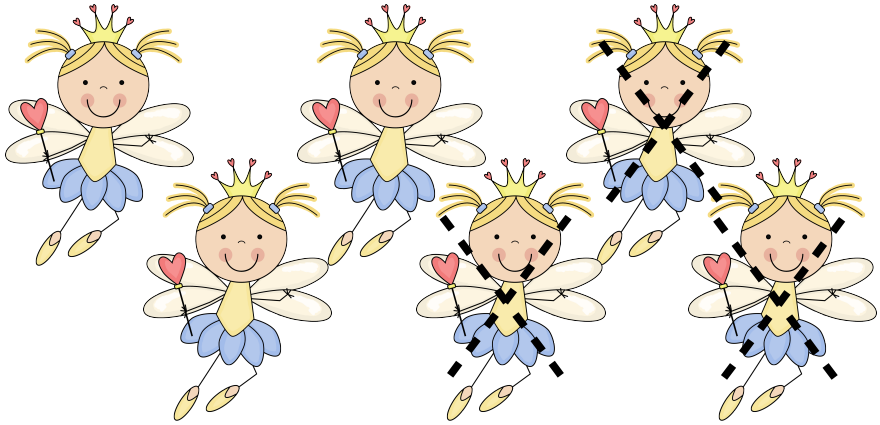

= ☐

____ - ____ = ____

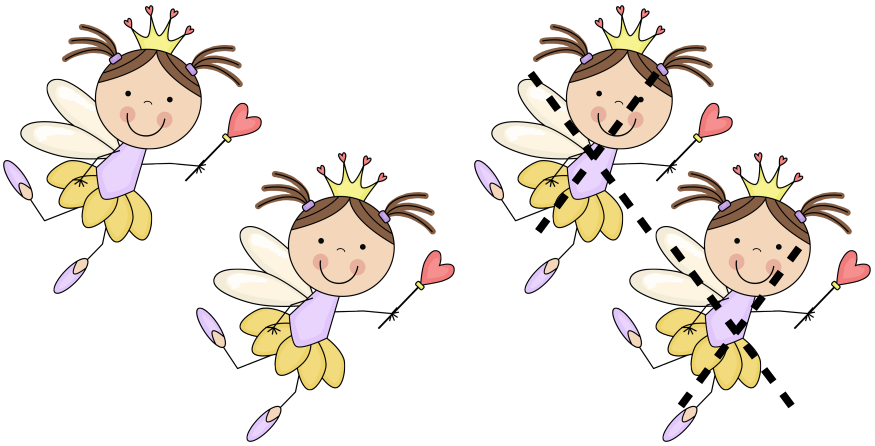

= ☐

____ - ____ = ____

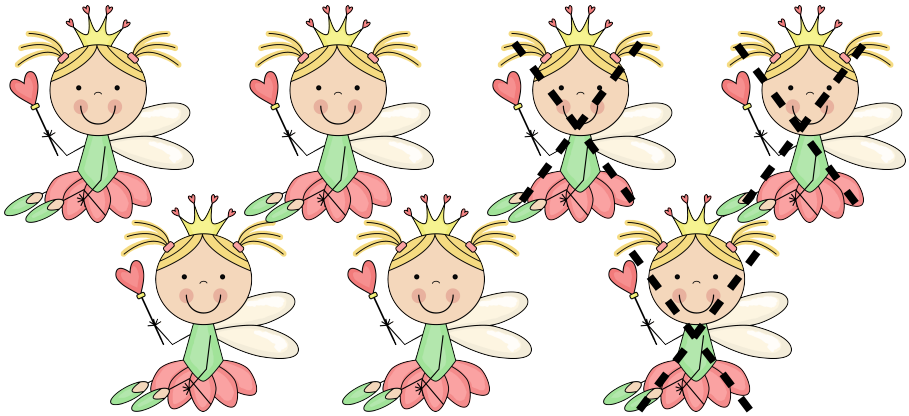

= ☐

____ - ____ = ____

©RoyalBaloo.com

Fairy Coin Matching

15¢

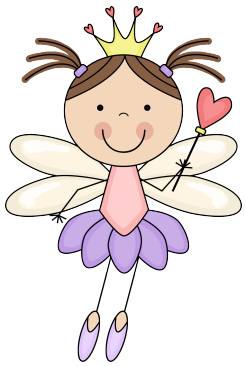

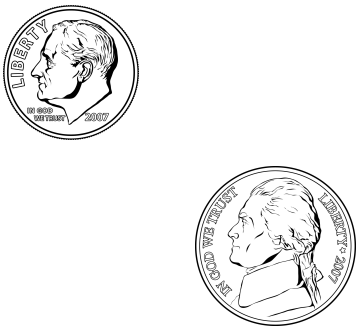

80¢

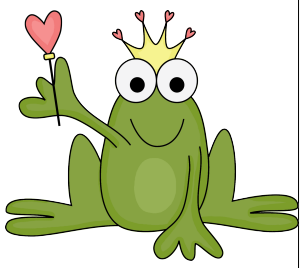

70¢

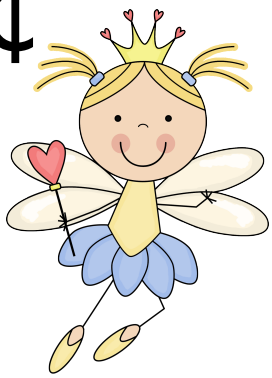

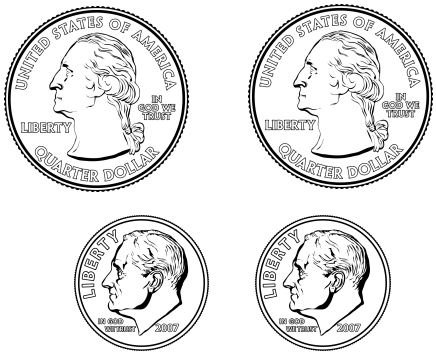

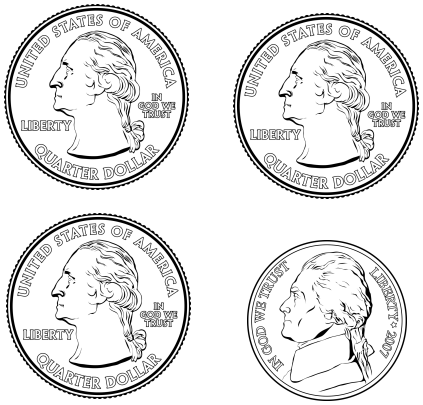

36¢

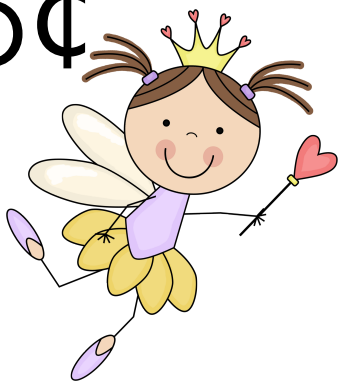

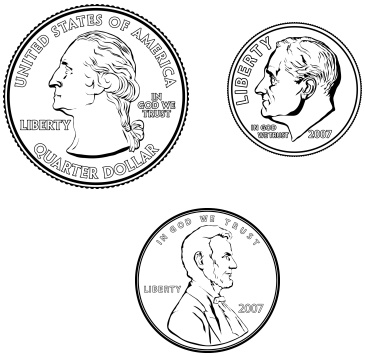

56¢

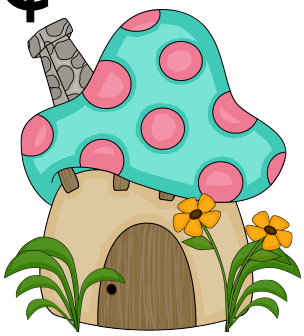

53¢

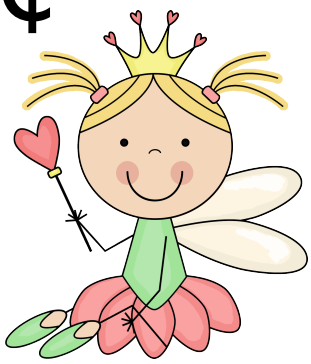

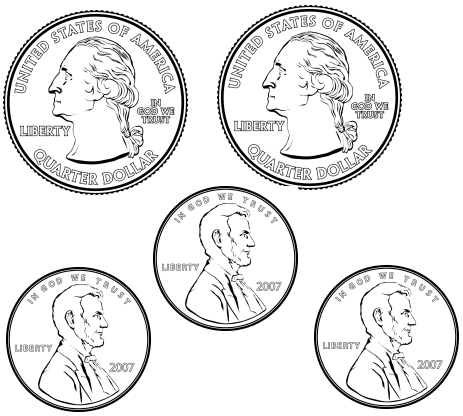

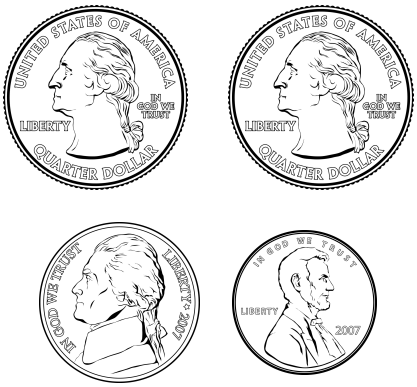

©RoyalBaloo.com

Sort the Fairies to the Correct Hut

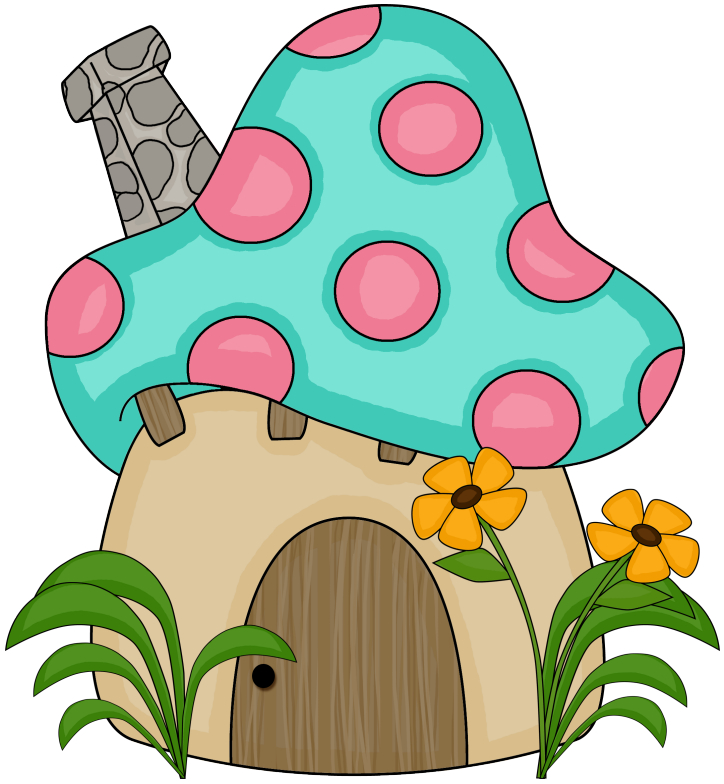

odd

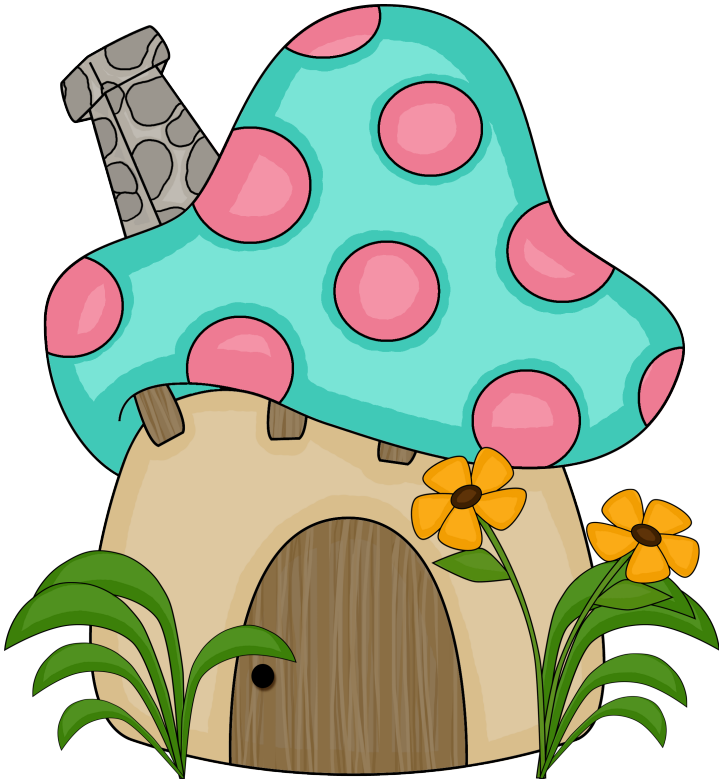

even

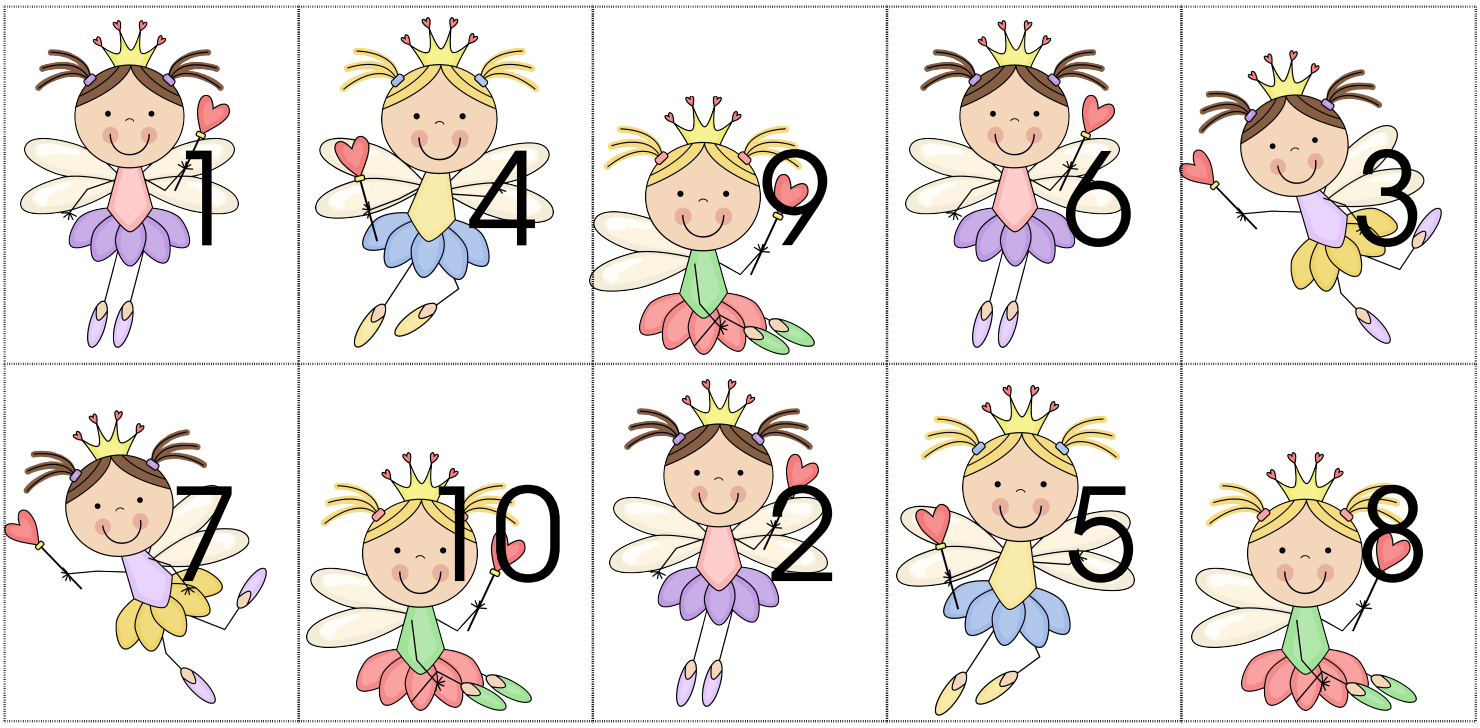

©RoyalBaloo.com

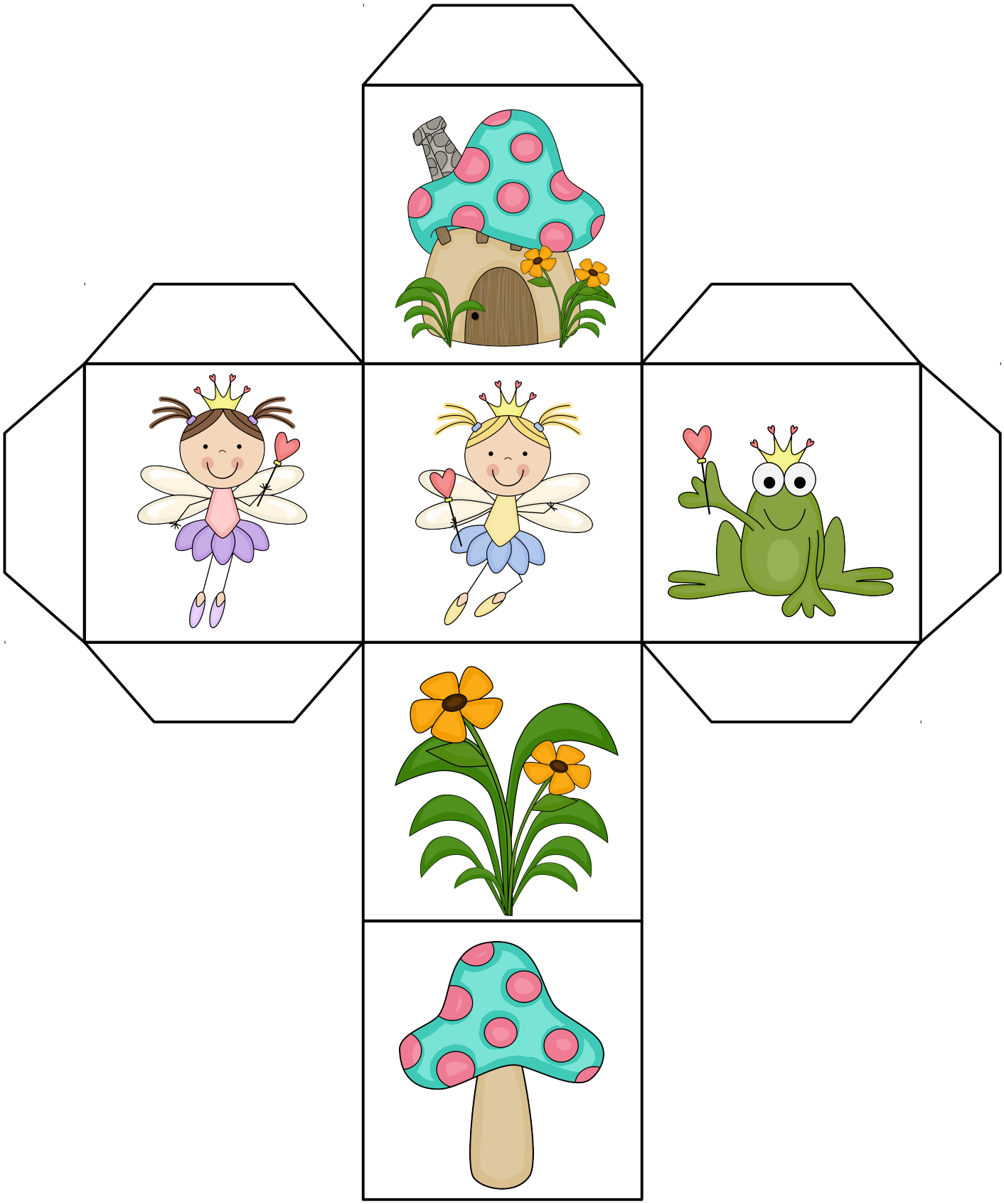

©RoyalBaloo.com

Roll and Graph

10						
9						
8						
7						
6						
5						
4						
3						
2						
1						
	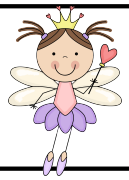	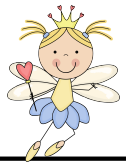	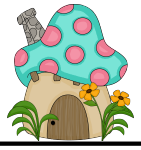	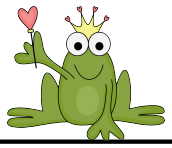	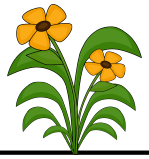	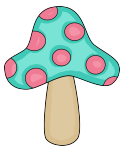

©RoyalBaloo.com

Roll and Tally

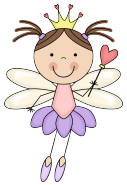

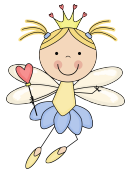

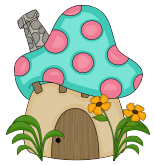

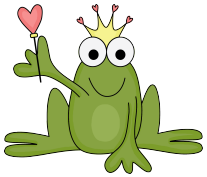

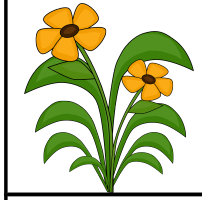

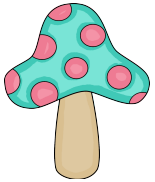

Put together the die. Roll and use tally marks to mark what you have rolled. Add up the totals and write in the box. Then figure out which one you rolled the most and least.

Which one had the most?

Which one had the least?

©RoyalBaloo.com

Beginning Sounds

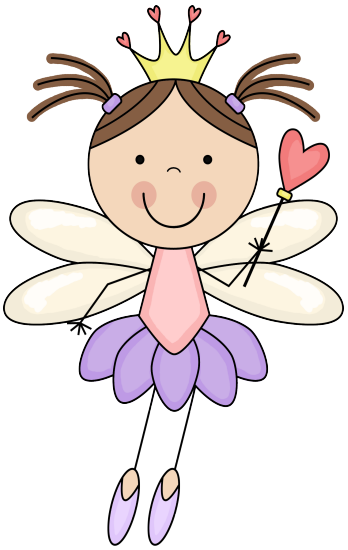	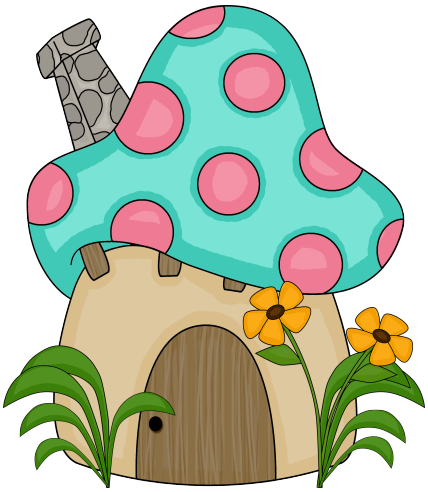	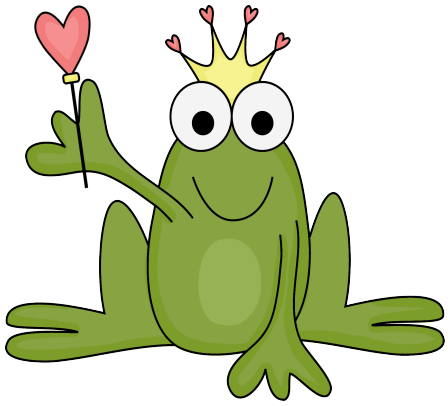
F C T	P H L	R G F
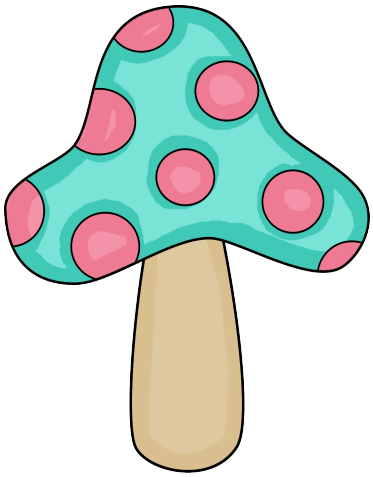	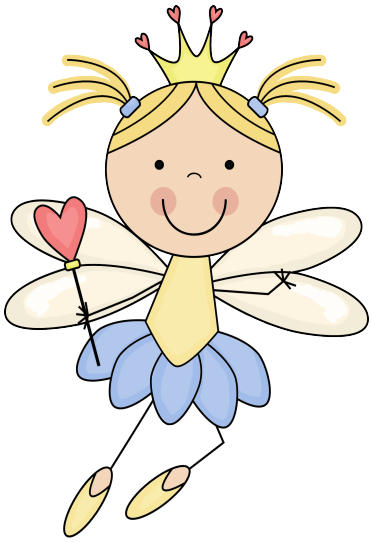	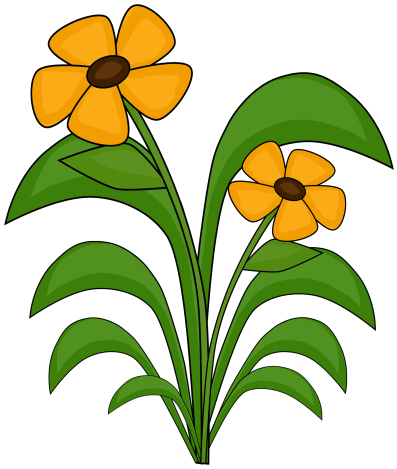
Z S M	J F D	F Y N

©RoyalBaloo.com

Writing

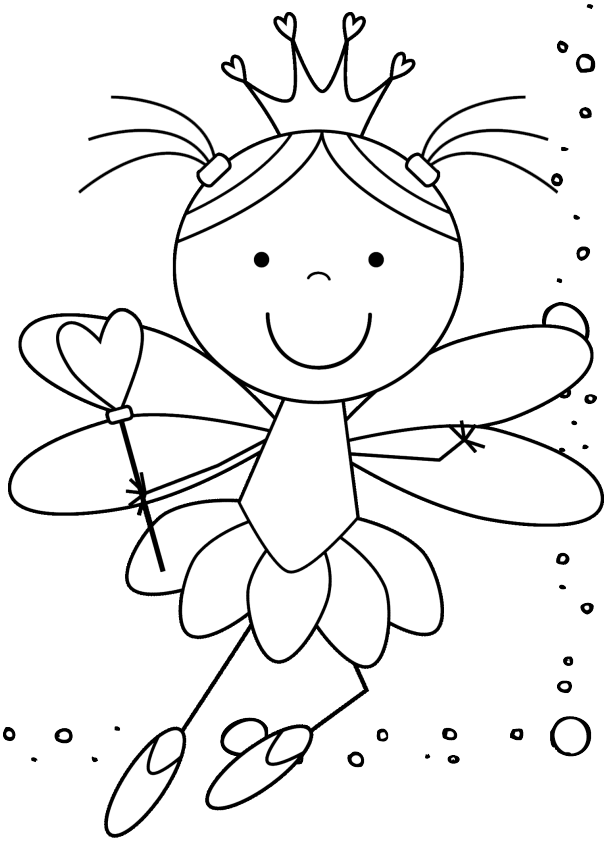

Write a sentence about fairies and draw a picture

©RoyalBaloo.com

Measuring

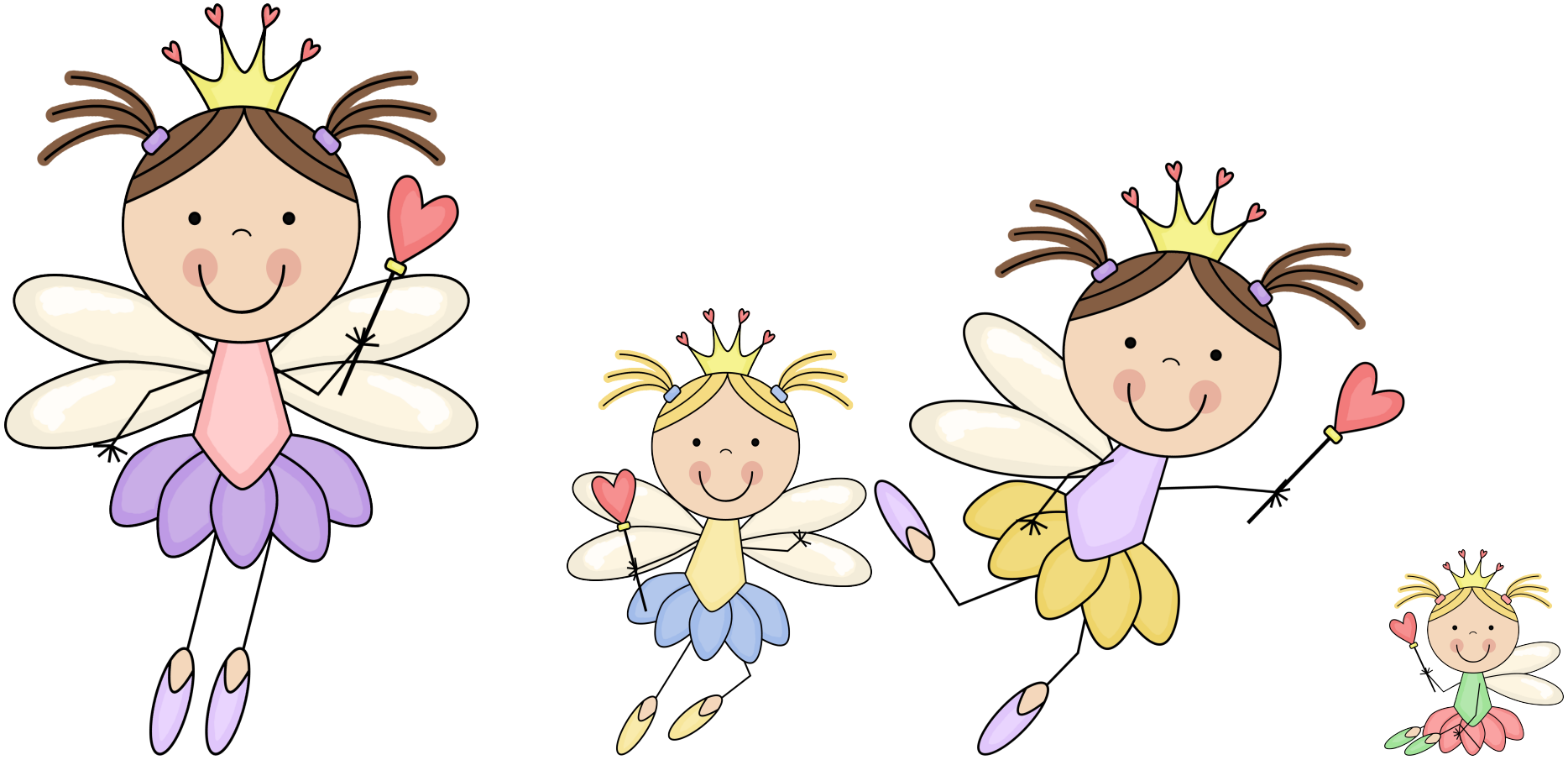

Measure the fairies with a ruler or paper clips. Write the measurement next to the fairy.

©RoyalBaloo.com